Anatomical and Functional divisions.

1. Draw a flow chart to summarize the Anatomical and Functional divisions of the Nervous System

2.

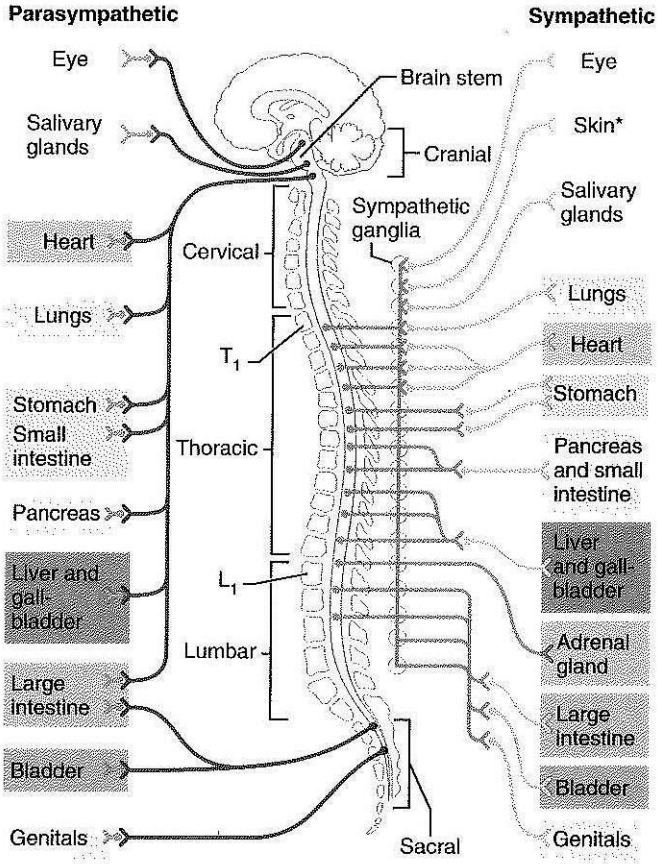

The Figure below provides an overview of the subdivisions of the autonomic nervous system. Using the diagram as reference briefly describe how the parasympathetic and sympathetic subdivisions differ both in terms of their anatomy and physiology

3. Name the neurotransmitters and their receptors most commonly found in the ANS.

4. Anatomy of brain

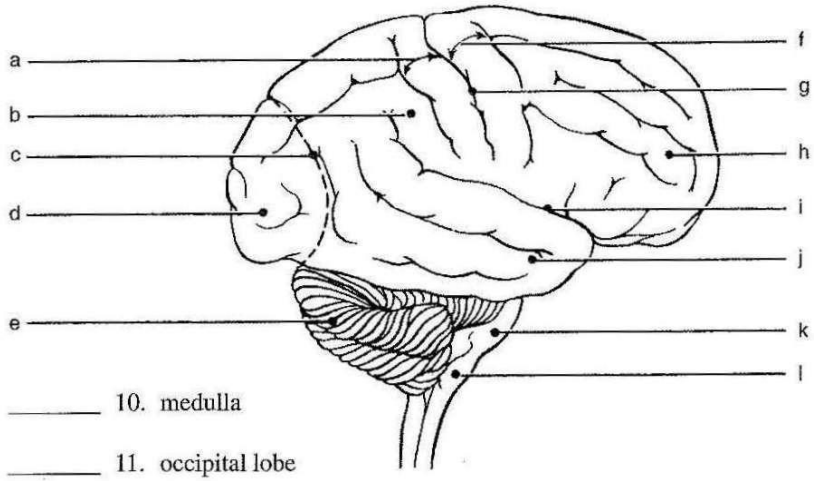

Match the letters on the diagram of the human brain (right lateral view) to the appropriate terms listed at the left.

_____ 1. frontal lobe

_____ 2. parietal lobe

_____ 3. temporal lobe

_____ 4. precentral gyrus

_____ 5. parieto-occipital sulcus

_____ 6. postcentral gyrus

_____ 7. lateral sulcus

_____ 8. central sulcus

_____ 9. cerebellum

_____ 10. medulla

_____ 11. occipital lobe

_____ 12. pons

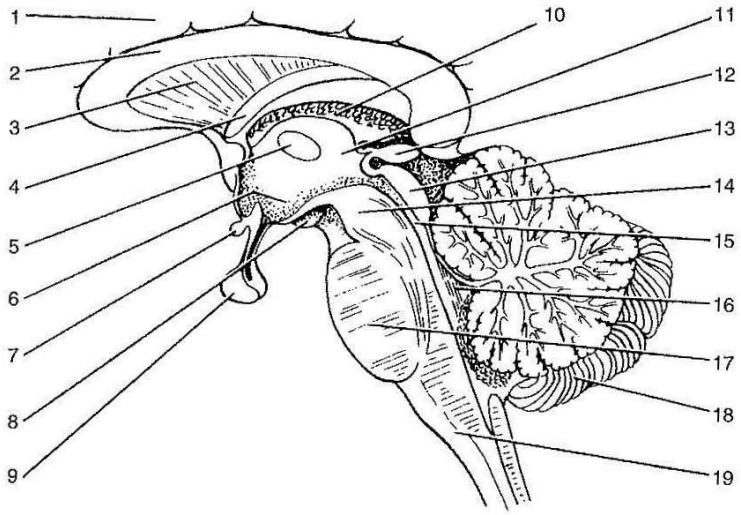

Identify the structures on the following sagittal view of the human brain stem and diencephalon by matching the numbered areas to the proper terms in the list.

_____ a. cerebellum

_____ b. cerebral aqueduct

_____ c. (small part of) cerebral hemisphere

_____ d. cerebral peduncle

_____ e. choroid plexus

_____ f. corpora quadrigemina

_____ g. corpus callosum

_____ h. fornix

_____ i. fourth ventricle

_____ j. hypothalamus

_____ k. intermediate mass

_____ l. mammillary bodies

_____ m. medulla oblongata

_____ n. optic chiasma

_____ o. pineal gland

_____ p. pituitary gland

_____ q. pons

_____ r. septum pellucidum

_____ s. thalamus

5. Pair the structure with the description:

Name of Structure:

a. Medulla oblongata
b. Pons
c. Midbrain (corpora quadrigemina, superior And inferior colliculi
d. Hypothalamus
e. Thalamus
f. Left cerebral hemisphere
g. Right cerebral hemisphere
h. Frontal lobe
i. Parietal lobe
j. Temporal lobe
k. Occipital lobe
l. Corpus callosum & anterior commissure

Description:

i. Crude perception of sensations & emotions and relaying afferent/efferent impulses to/from the cerebrum
ii. Perception of sensations of touch, temp., taste & body position (kinesthetic sensation)
iii. Filter and relay visual (superior colliculi) & auditorystimuli (inferior colliculi); reflexive control of eye movement, focusing lens and pupil diameter
iv. Reflexive, involuntary control of heart, breathing & blood vessels
v. Dominates in non-speech sounds (melodies, laughing, etc.), in spatial perception & in holistic, artistic & emotional concepts
vi. Communication between the two cerebral hemispheres
vii. Perception of auditory sensations & related speech centers
viii. Subconscious control & coordination of voluntary muscle
ix. Dominates in speech sounds & in understanding sequential, rational & analytical concepts
x. Timing of subconscious breathing
xi. Perception of visual sensations
xii. Control of ANS & pituitary gland and, thereby, regulates involuntary body functions, homeostasis
xiii. Voluntary control over muscles, learning, planning, higher psychological functions

6.

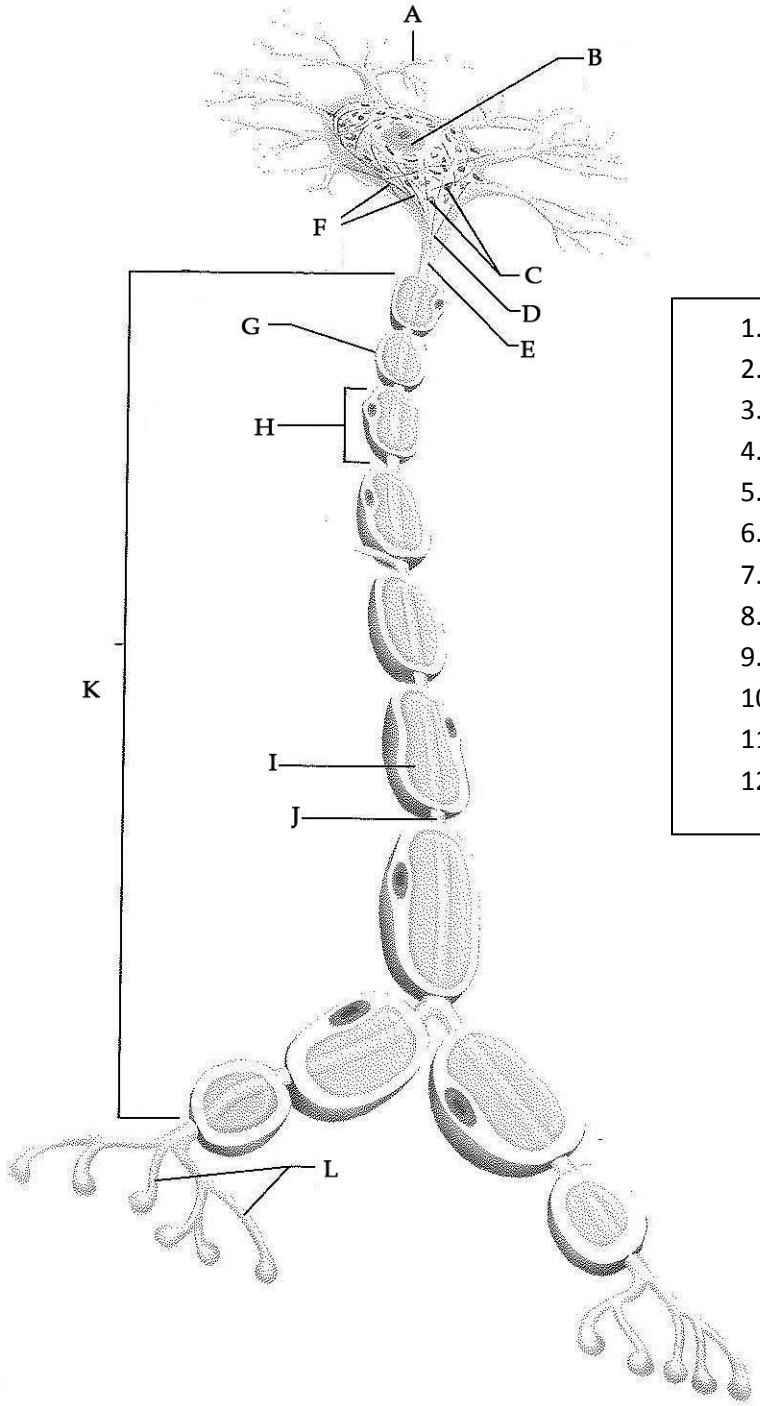

Anatomy of the neuron. Identify the structures in the figure below:
   A TYPICAL MOTOR NEURON

(a)

1. Schwann cell _____
2. Nucleus _____
3. Neurilemma _____
4. Axon hillock _____
5. Dendrites _____
6. Axon _____
7. Axon Terminal _____
8. Nissl Bodies _____
9. Initial segment _____
10. Neurofilaments _____
11. Node of ranvier _____
12. Myelin sheath _____

7.

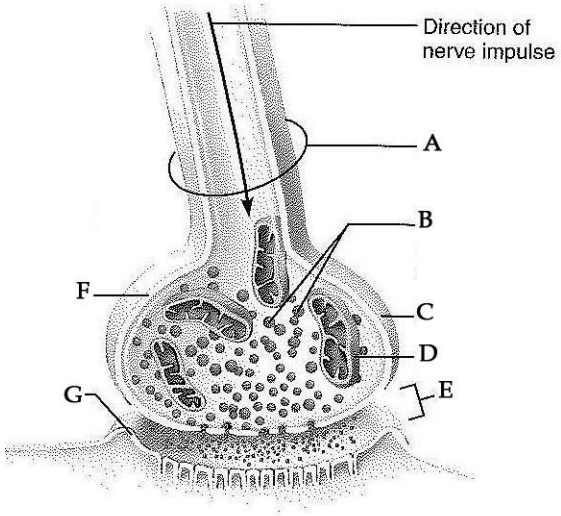

Anatomy of the synapse. Identify the structures in the figure below:
   THE SYNAPTIC CLEFT

1. Presynaptic membrane _____
2. Axon _____
3. Synaptic cleft _____
4. Synaptic vesicle _____
5. Post synaptic membrane _____
6. Mitochondrion _____
7. Axon terminal _____

8. Define action potential and describe the main events that occur during an action potential

9. What is the role of myelin in signal transduction?

10. What is the role of the chemical synapse and why is it so important?